# Lesson 7 ~ Classifying Triangles

Name_____ Period_____ Date_____

**Classify each triangle by its angle measures.**

**1.**

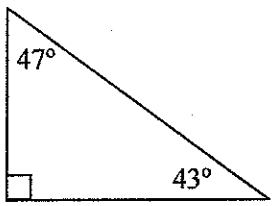


**2.**

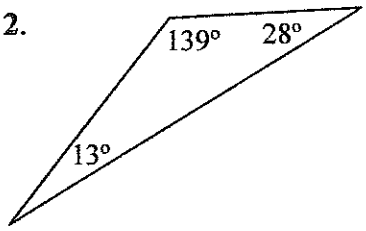


**3.**

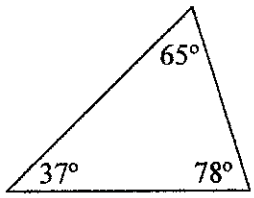


**Classify each triangle by its side lengths.**

**4.**

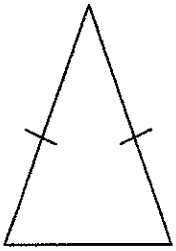

**5.**

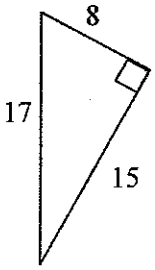


**6.**

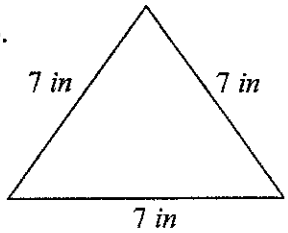


**Classify each triangle by its angle measures and side lengths.**

**7.**

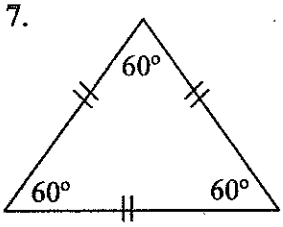


**8.**

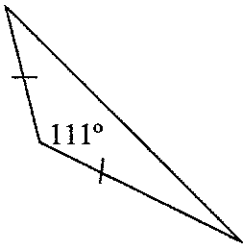


**9.**

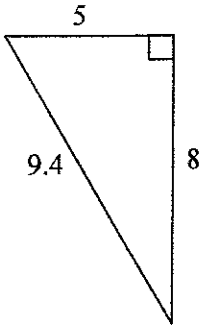


**Draw and label each triangle to match each description.**

**10.** Acute ΔMAN

**11.** Isosceles, Obtuse ΔTPU

**12.** Right, Scalene ΔWAP

**13.** Equilateral ΔLDY